


Resultantbestämning I


Namn: _____

Man drar i/trycker på en lättrollande vagn med krafter enligt nedan.
Bestäm resultatens storlek och riktning i respektive fall.


(a)



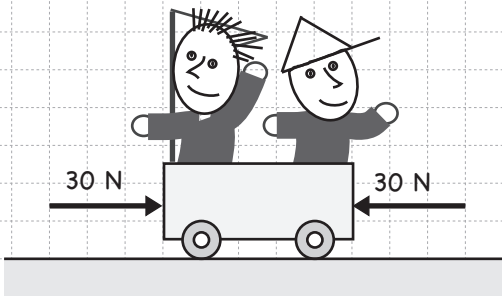
(b)



(c)



(d)



(e)

